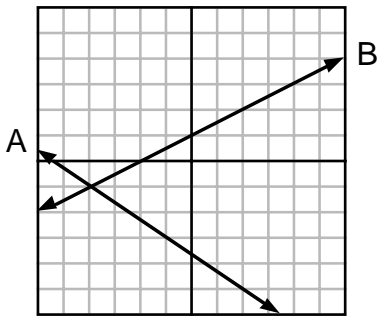

What is the solution to the system of equations shown above?

What is the slope of a line parallel to the line A?

What is the slope of a line perpendicular to the line B?

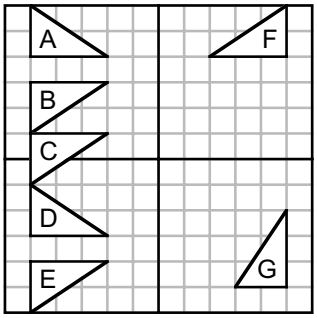

Which triangle results from reflecting triangle A across the X axis?

$\frac{3}{4} + \frac{1}{6} =$

Eric can ride his bike five miles in 20 minutes. At this rate, how far could he go in an hour and a half?

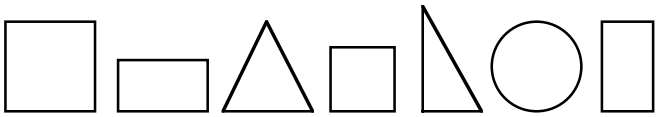

Which figures are congruent?

A B C D E F G

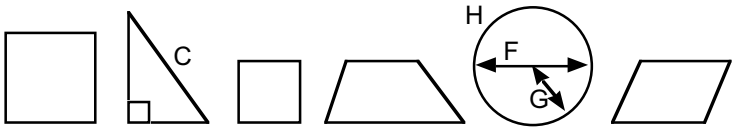

A B D E J K

Identify:

parallelogram	circumference
trapezoid	hypotenuse
radius	diameter
quadrilateral	similar polygons

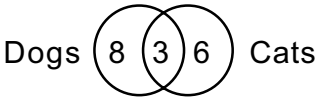

How many pet owners have dogs?
How many have cats?
How many have a cat and a dog?
How many pet owners were surveyed?

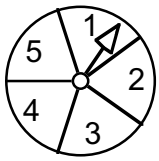

What is the probabability that the spinner will stop at #3?

What is the probabability that the spinner will stop at any number but #2?

What is the probabability that the spinner will stop at an even number?

For lunch, you may choose beef, fish or chicken, with either rice or potatoes, plus cola, lemonade, tea, coffee or milk.
How many possible ways can you order lunch?